The Institution of
StructuralEngineers

International HQ,
47-58 Bastwick Street,
London EC1V 3PS, UK

T +44 (0)20 7235 4535
E membership@istructe.org

www.istructe.org

Chartered Membership Supplementary Examination

Tuesday 18 July 2023

Structural Engineering Design and Practice

09.30 – 13.00

A period of fifteen minutes is provided for reading the question paper, immediately before the commencement of the examination. Candidates are not permitted to write in answer sheets, or on drawing paper or to use a calculator during this time. Candidates must satisfy the Examiners in ONE question.

Important

The written answer to the question selected and any A3 drawings must bear the candidate's number and the question number at the bottom of the page. Only the answer sheets supplied by the Institution may be used. The candidate's name should not appear anywhere in the script.

Notes to Candidates

1. TO PASS THE EXAMINATION, CANDIDATES MUST ACHIEVE AT LEAST 40 MARKS.
2. Candidates should note that Figures are produced to illustrate the question and are not necessarily drawn to scale. Figured dimensions should be followed.
3. A fair proportion of marks will be awarded for the demonstration of an understanding of fundamental engineering concepts, as distinct from calculation of member forces and sizes.
4. In all questions 100 marks are allocated across three parts.
5. The Examiners are looking for sound structural designs. It should also be remembered that aesthetics, economy and function are important in any competent engineering scheme.
6. Any assumptions made and the design data and criteria adopted must be stated.
7. Clear drawings and sketches are required. They do not have to be to a defined scale, but should be in proportion.
8. Candidates will not be allowed to include any previously prepared calculations, notes, sketches, diagrams, computer output or other similar material in their answer sheets or A3 drawings. Any previously prepared information submitted by candidates will be ignored by the examiners.
9. Candidates may not bring into the examination room any electronic devices capable of wireles communication, optical photography or scanning.

   The following devices are not permitted: Mobile phones, Laptops, notebooks or portable computers and similar devices, iPads, tablets and similar devices, E-readers (e.g. Kindle) and similar devices, Cameras, optical scanners and similar devices.

   Any candidates arriving at the examination room with such devices will be asked to switch them off and place them in a sealed bag kept by the Invigilator for the duration of the exam, which includes the lunch period.
10. This paper is set in SI Units.

Now read 'Reminder' on page 3.

Chartered Membership Supplementary Examination, a reminder from your Examiners

The work you are about to start has many features in common with other examinations which you have tackled successfully but it also has some which are unusual.

As in every examination you must follow carefully the NOTES FOR CANDIDATES set out for your guidance on the front cover of this paper; allocate the available time sensibly and set out your work in a logical and clear way.

The unusual requirement of the examination is that you demonstrate the validity of the training and experience that you have acquired in recent years.

The Institution must be satisfied that you are able to bring all the various skills you are expected to possess to the effective solution of structural design problems whether or not the problem is presented in terms that are within your actual experience.

Chartered Structural Engineers must have the ability to design and a facility to communicate their design intentions. Where you are required to list and discuss possible structural solutions you must show by brief, clear, logical and systematic presentation that you understood the general structural engineering principles involved.

In selecting and developing your design you should also remember the guidance given in the Institution's report, Structural design - achieving excellence, and in particular:

(1) "the structure must be safe",

(2) "a good design has certain typical features – simplicity, unity and necessity",

(3) "the structure must fulfil its intended function".

If you have difficulty in deciding the correct interpretation of a question, pay particular attention to point 6. notes to candidates, on the front cover. The examiners will take into account your interpretation – and the design you base on this – if this is clearly stated at the beginning of your answer.

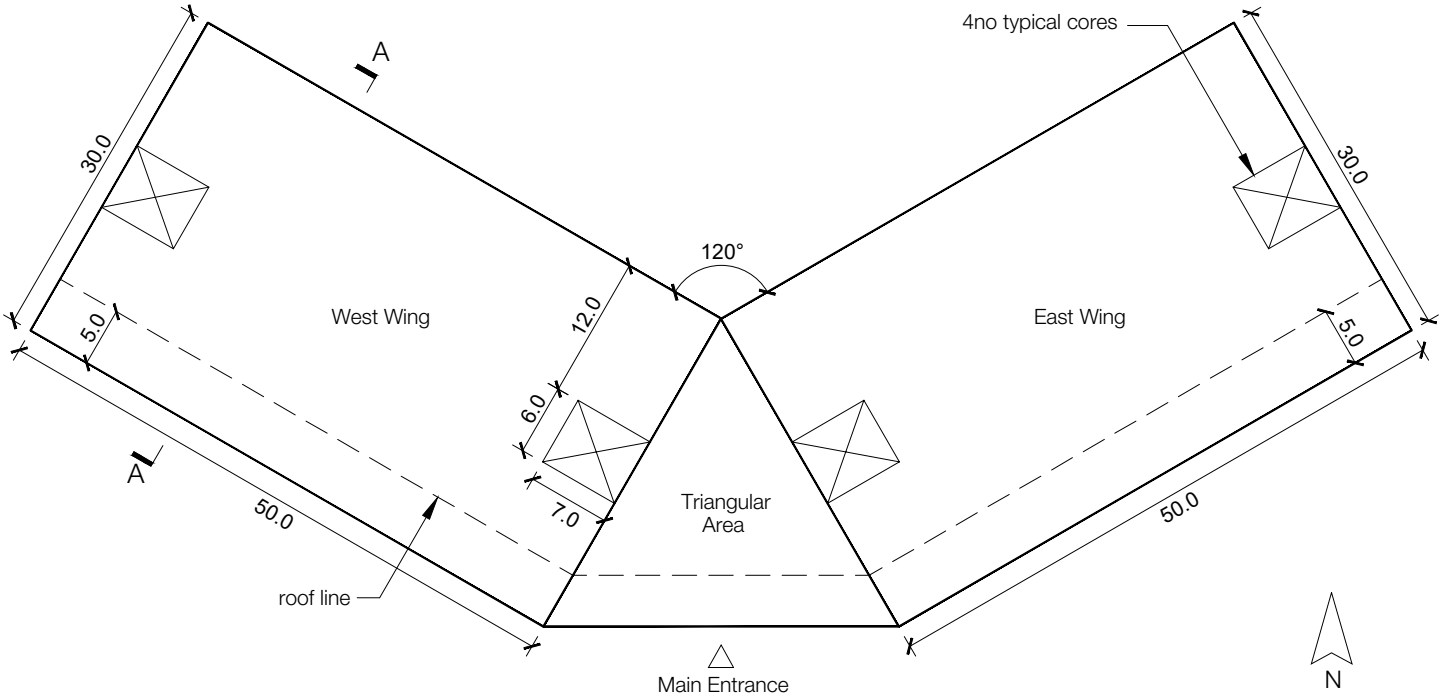

PLAN

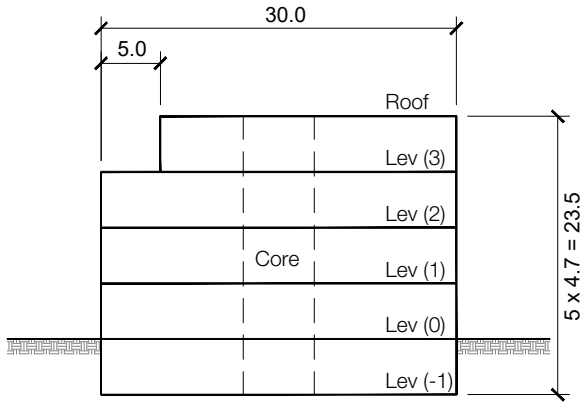

SECTION A-A

NOTE: All dimensions are in metres.

FIGURE Q1

Q1. Medical Centre Building

Client's requirements

1. The client requires a new medical centre building in the outskirts of a main city. The building comprises two east and west wings at 120 degrees connected through a triangulated area at the middle and is to be constructed in four levels above the ground with one basement floor, see Figure Q1.
2. The triangular area includes a ground floor (level 0) atrium with main entrance to the building. The top floor (level 3) is setback throughout the south side (both wings and middle triangular section) to accommodate a roof garden 5m wide (measured on plan of wings). The plantroom is located in the basement (level -1).
3. The minimum internal column spacing shall be 7m (excluding distance to core walls) and a maximum of 8 internal columns are permitted in each wing. Columns are permitted around the lift/elevator/stair cores. Columns are permitted on elevations, but no columns shall be visible within a glazed panel.
4. Lift/elevator shafts and stairs are accommodated in 4 core areas as shown in Figure Q1. No other stairs or lifts/elevators are permitted.
5. The minimum clear floor to ceiling height shall be 3m at all levels. A mechanical services zone of minimum 0.50m depth need to be allowed at all levels. The overall height above the ground (level 0) shall not exceed 20m. The floor-to-floor heights are shown in Figure Q1.
6. The building is glazed 50% on south elevations of east and west wings and the south front entrance and 25% elsewhere.
7. No bracings or shear walls are permitted internally, except around lift/elevator/stair cores. Externally no bracings or shear walls are permitted within the glazed panels.
8. The roof is flat with access for maintenance only.
9. A minimum fire resistance period of 2 hours is required for structural elements.

Imposed loading

10. Roof 1.00 KN/m^2
    Floors & roof garden 5.0 KN/m^2
    Plantroom 7.5 KN/m^2

Site conditions

11. The site is flat. The basic wind speed is 50m/s on a 3-second gust; the equivalent mean hourly wind speed is 25m/s.
12. Ground Conditions:

0.0m – 1.0m	Made Ground
1.0m – 3.0m	Medium dense sand (N=22)
Below 3.0m	Dense sand (N=40)

Ground water was encountered at 10m below the ground level.

Omit from consideration

Detailed design of stairs/lifts/elevators, and façade cladding/glazing.

SECTION 1 (100 marks)

a) Prepare a design appraisal with appropriate sketches indicating two distinct and viable solutions for the proposed structure including the foundations. These must include appropriate concept calculations to justify each scheme. Review and critically appraise the schemes, and identify the solution you recommend, giving reasons your choice. (60 marks)

b) Identify and prepare detailed drawings to outline the critical structural details within the chosen scheme. (20 marks)

c) Prepare a detailed outline construction programme which must reflect the method of construction. (20 marks)

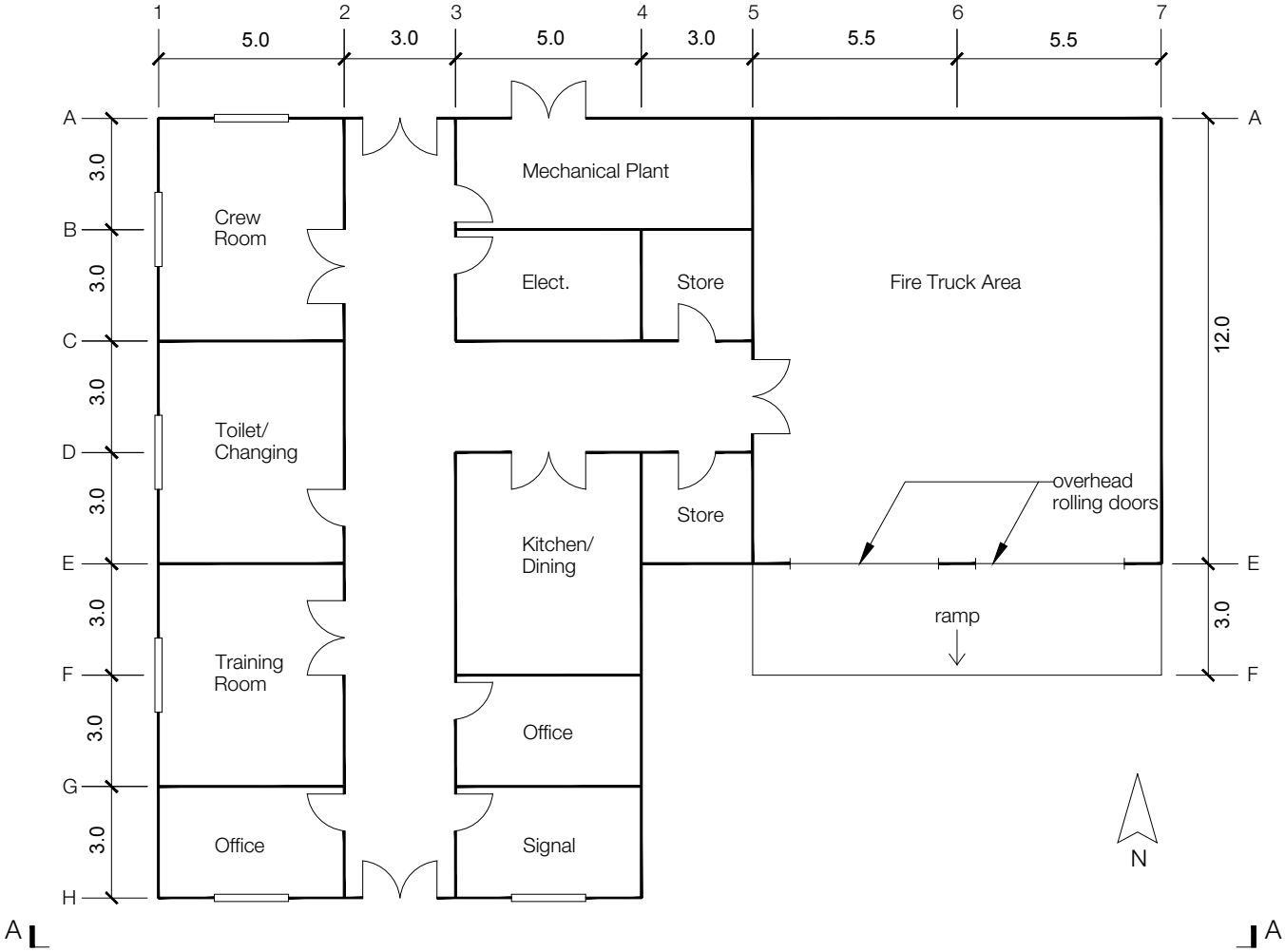

PLAN

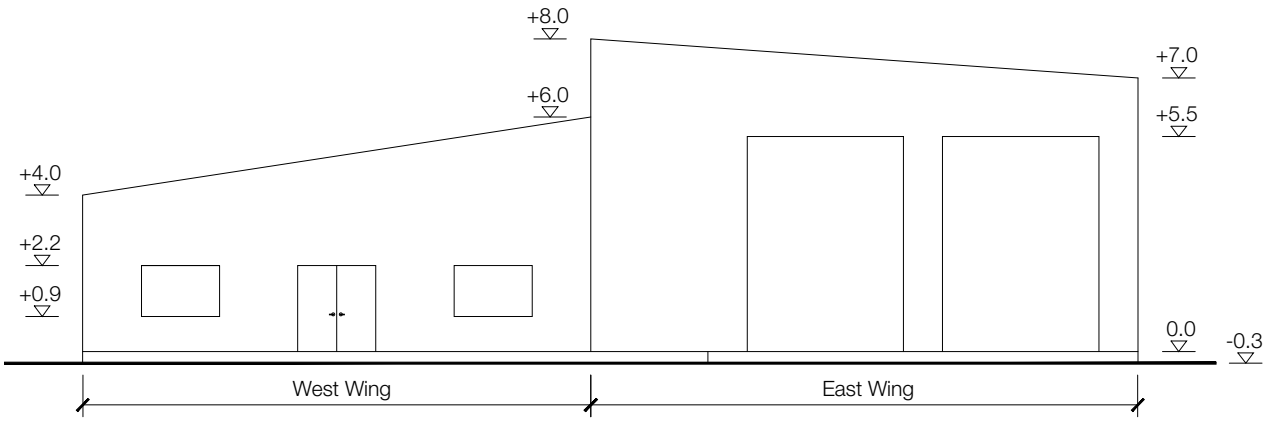

SECTION A-A

NOTE: All dimensions are in metres.

FIGURE Q2

Q2. Airport Secondary Fire Station Building

Client's requirements

1. A secondary fire station building at a regional airport; see Figure Q2.
2. The single storey building comprises two wings. Offices with training and welfare facilities are in the west wing. Garage parking for two fire engines is located in the east wing; no internal columns are permitted in the fire truck area.
3. Corridors are 3m wide, windows are 2m wide by 1.3m high with windowsills at 0.9m above floor level. Doors are 2.2m high, single doors are 1m wide and double doors 2m wide.
4. A minimum floor to ceiling height of 2.5m is required for the west wing of the building.
5. Two overhead rolling doors to the east wing, each to provide a clear vertical height of 5.5m and a clear width of 4.5m for the fire trucks.
6. The sloping roof is for maintenance only access.
7. Materials for the external envelope of the building are to be selected to minimise energy consumption.
8. The building is to have a 1-hour fire rating. Fire doors are to be provided between the fire truck area and the west wing of the building.

Imposed loading

9.

Roof	0.6 kN/m^2
Ceilings and services	0.3 kN/m^2
West section floors including plant	5.0 kN/m^2
Engine enclosure floor	10.0 kN/m^2

Site conditions

11. The regional airport is located in an open flat area 16 kilometers from the nearest town.
Basic wind speed is 44.0m/s based on a 3-second gust; the equivalent mean hourly speed is 22.0m/s.
Ground conditions

Ground level – 0.3m	Topsoil
0.3m – 3.0 m	Medium SAND and Gravel. N = 15 increasing to 20 with depth.
Below 3.0 m	Stiff Clay. C = 250 kN/m^2.

Groundwater was encountered at 2.0m below ground level.

Omit from consideration

11. Design of roller doors, associated services and the external ramp.

SECTION 1 (100 marks)

a) Prepare a design appraisal with appropriate sketches indicating two distinct and viable solutions including the foundations. These must include appropriate concept calculations to justify each scheme. Review and critically appraise the schemes and identify the solution you recommend giving reasons for your choice. (60 marks)

b) Identify and prepare detailed drawings to outline the critical structural details within the chosen scheme (20 marks)

c) Prepare a detailed outline construction programme which must reflect the method of construction (20 marks)

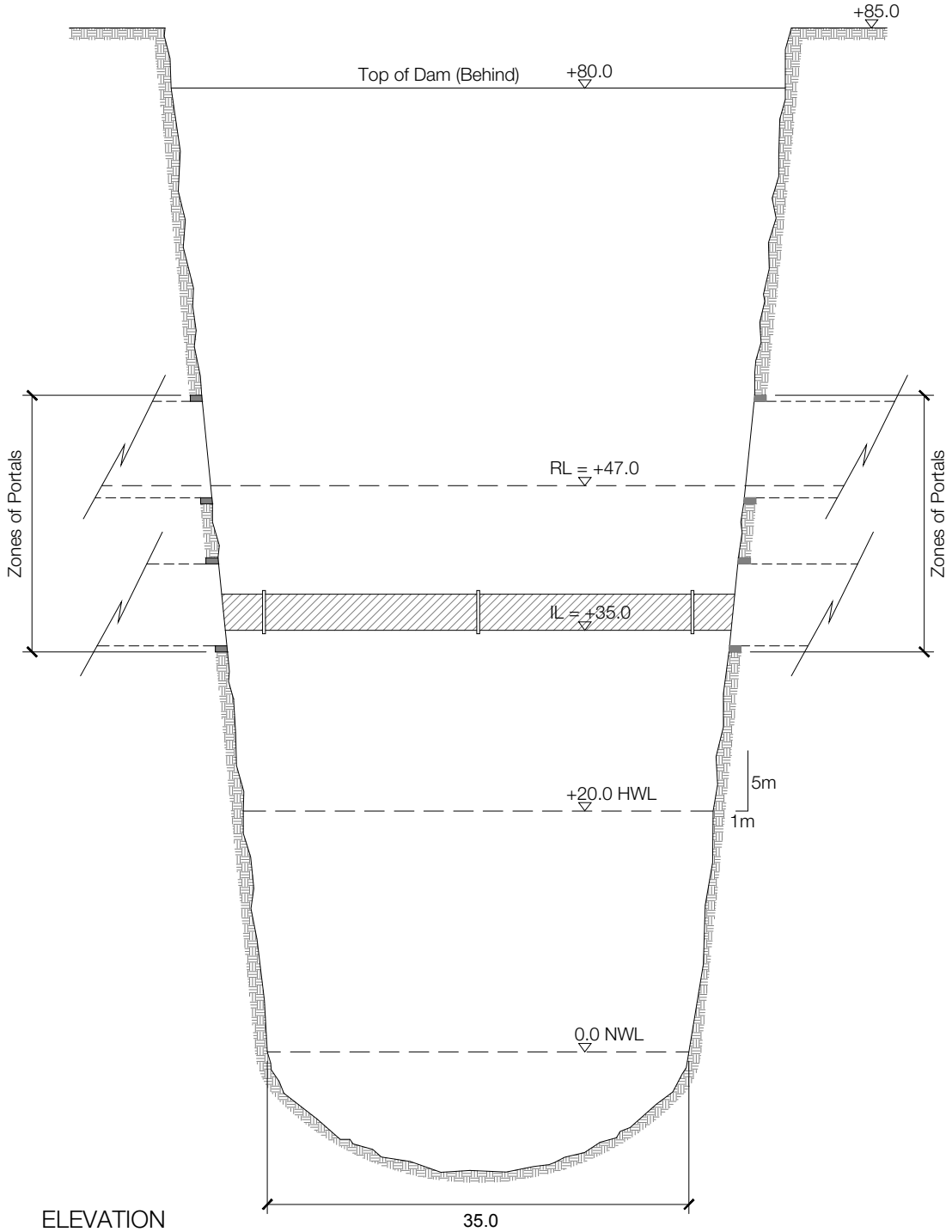

ELEVATION

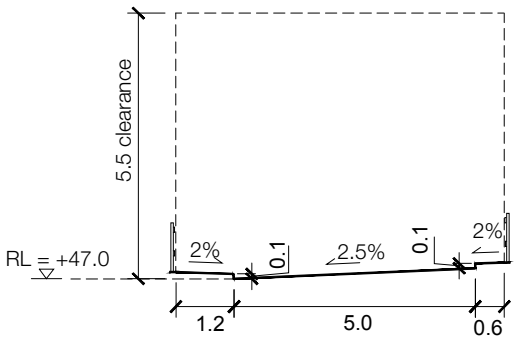

UPPPER LEVEL

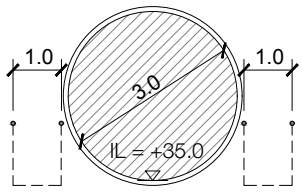

LOWER LEVEL

DECK CROSS SECTIONS

NOTE: All dimensions are in metres.

FIGURE Q3

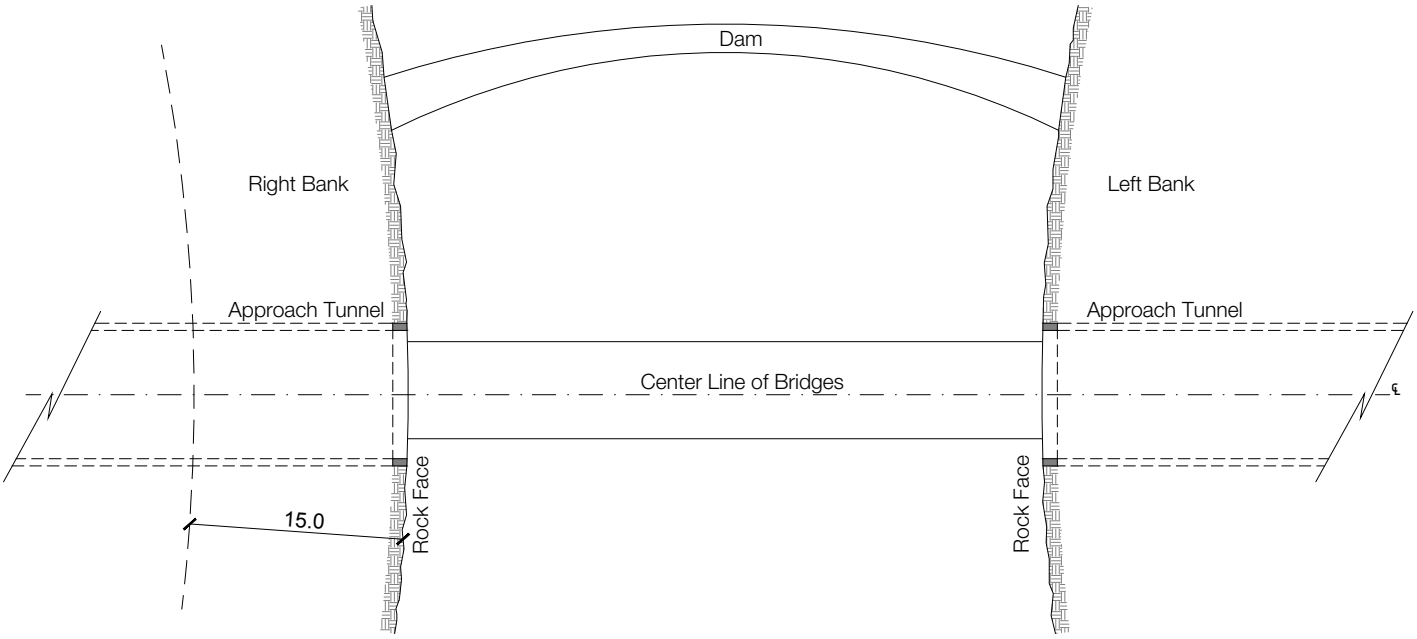

PLAN

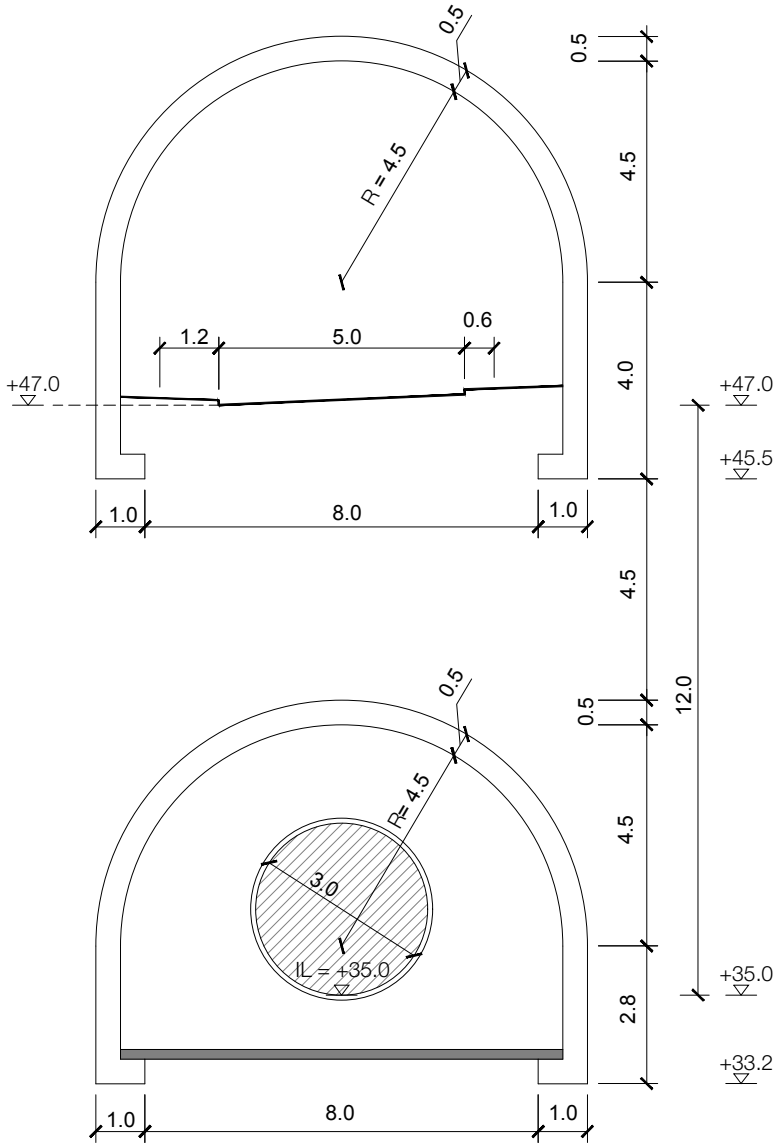

TUNNEL ELEVATION

NOTE: All dimensions are in metres.

FIGURE Q3

Blank page

Q3. Water Pipe and Access Road bridge

Client's requirements

1. The structure is part of a new hydro power plant located in a mountainous region. The bridge is set downstream to a dam and crosses a deep natural gorge between steep rock faces. The structure needs to carry a service road at the upper level and a large carrier pipe full of water at the lower level as shown in Figure Q3.
2. The road deck shall accommodate a 5m wide roadway with pedestrian access provided within 1.2m wide raised footpath on one side and a 0.6m wide raised verge on the opposite side. The edge of the upper deck shall accommodate vehicle containment parapets. A vertical clearance of 5.5m shall be provided above the upper deck.
3. The lower deck shall support a 3m internal diameter carrier pipe that will transport water across the gorge. A 1m wide access walkway with pedestrian handrails shall be positioned on either side of the pipe for inspection and maintenance of the conduit. The structure should have sufficient stiffness to minimise deflections of the carrier pipe under the effects of imposed live loads and remain elastic with maximum midspan deflections to be not greater than 70mm.
4. Access to the bridge decks is from existing tunnels formed into the rock on each side of the gorge.
5. The mountainous access to the site imposes delivery restrictions to the maximum length and sizes of components as 20m long, 3.5m wide and 3.5m tall. The bottom of the gorge contains a narrow river with variable water level. No temporary or permanent construction is permitted below water level.

Imposed loading

6. Vertical actions on the upper deck to be 10 kN/m^2 over the road and 5 kN/m^2 over the footpath and verge. Vertical action on the lower deck maintenance walkways to be 2 kN/m^2.
7. Self-weight of steel carrier pipe (including saddle supports) to be 15 kN/m.

Site conditions

8. The site is in a mountainous environment with a basic wind speed is 40 m/s based on a 3 second gust; the equivalent mean hourly wind speed is 20 m/s.
9. Allowable bearing pressure of 1500 kN/m^2 (outside the zone of portals) and allowable skin friction of 100 kN/m^2.
   Within the zone of portals (noted in Figure Q3 elevation), the allowable bearing pressure is limited to 250 kN/m^2.

Omit from consideration

10. Load effects on existing tunnels linings and portals.

SECTION 1 (100 marks)

a) Prepare a design appraisal with appropriate sketches indicating two distinct and viable solutions for the proposed structure including the foundations. These must include appropriate concept calculations to justify each scheme. Review and critically appraise the schemes, and identify the solution you recommend, giving reasons for your choice.

(60 marks)

b) Identify and prepare detailed drawings to outline the critical structural details within the chosen scheme.

(20 marks)

c) Prepare a detailed outline construction programme which must reflect the method of construction

(20 marks)

International HQ,
47-58 Bastwick Street,
London EC1V 3PS, UK

T +44 (0)20 7235 4535
E membership@istructe.org

www.istructe.org